FICHAS EDUCATIVAS

4 AÑOS MATEMÁTICA

INICIACION A LA SUMA

- *Escribe en el cuadro la cantidad de cada fruta.*

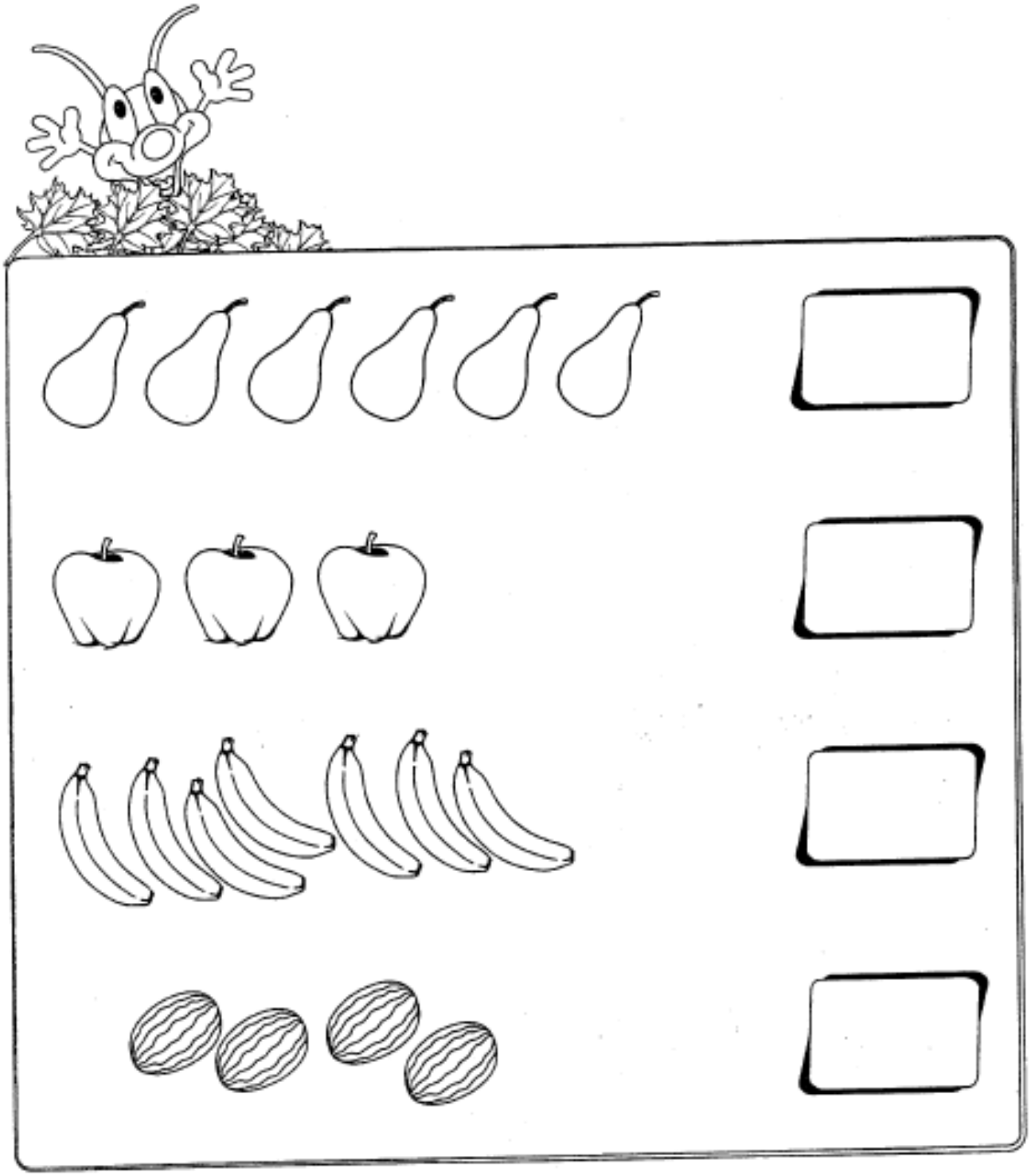

- *Escribe los números que faltan y completa las sumas.*

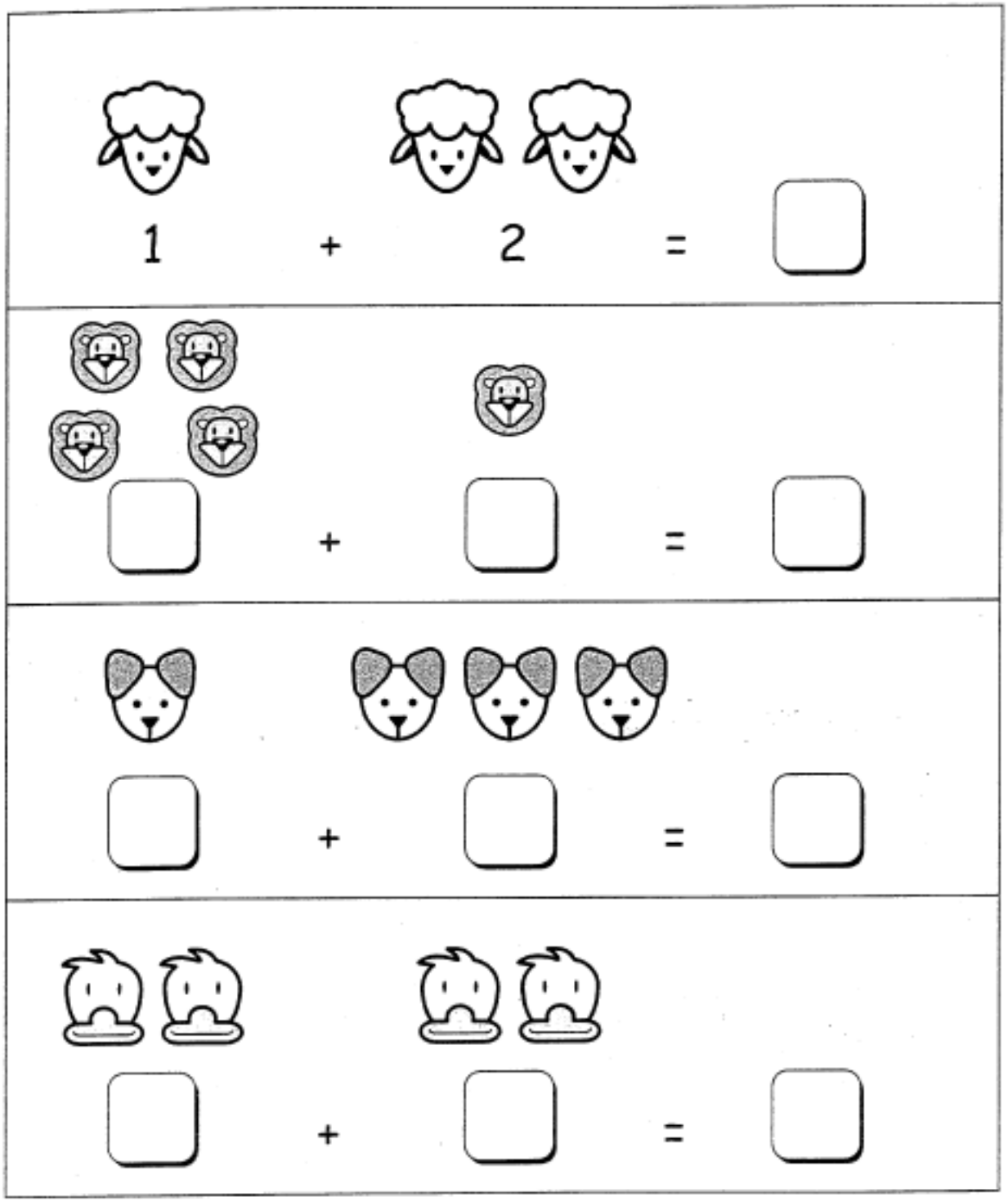

- *Completa y resuelve las sumas.*

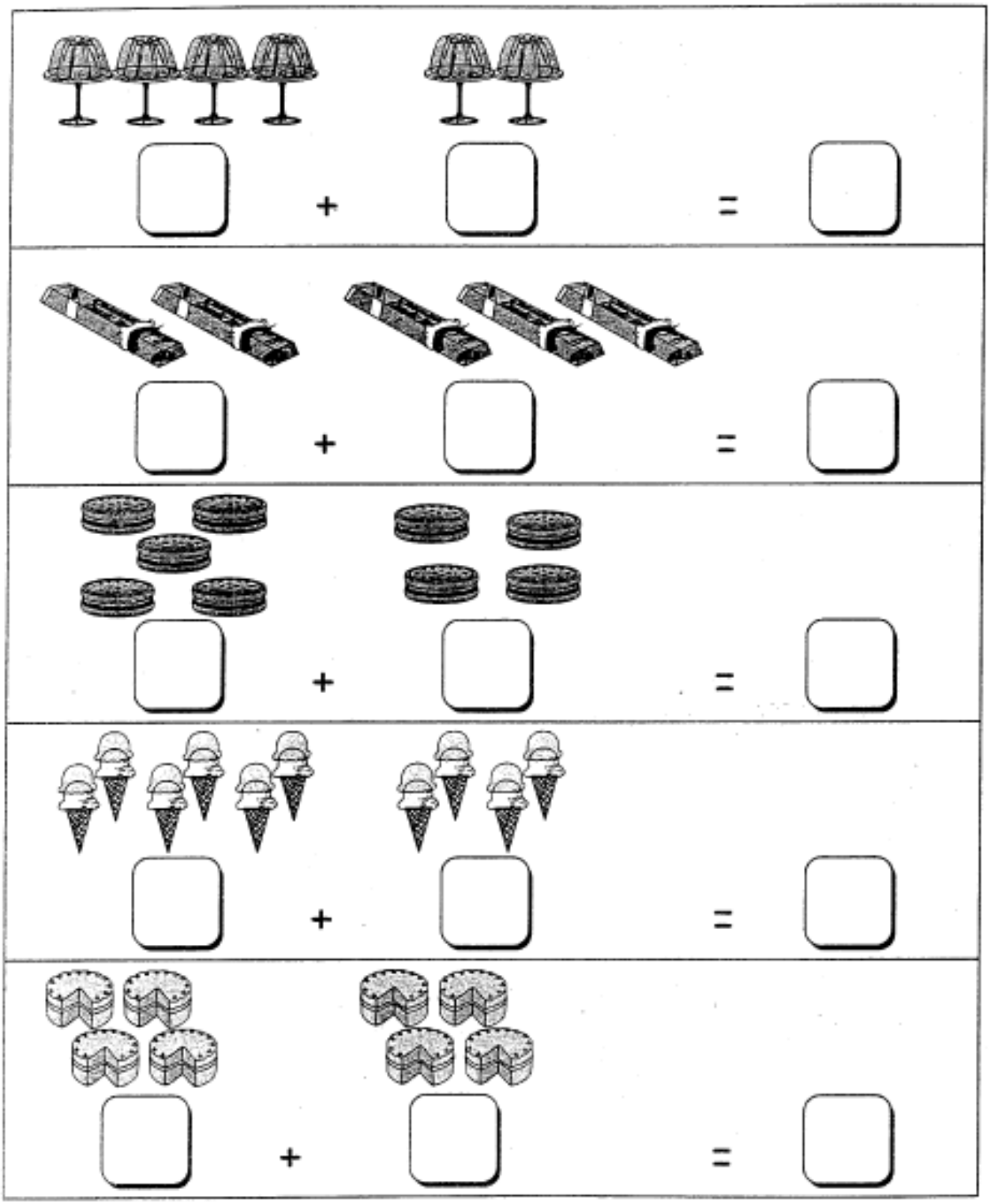

- *Sigamos resolviendo las sumas.*

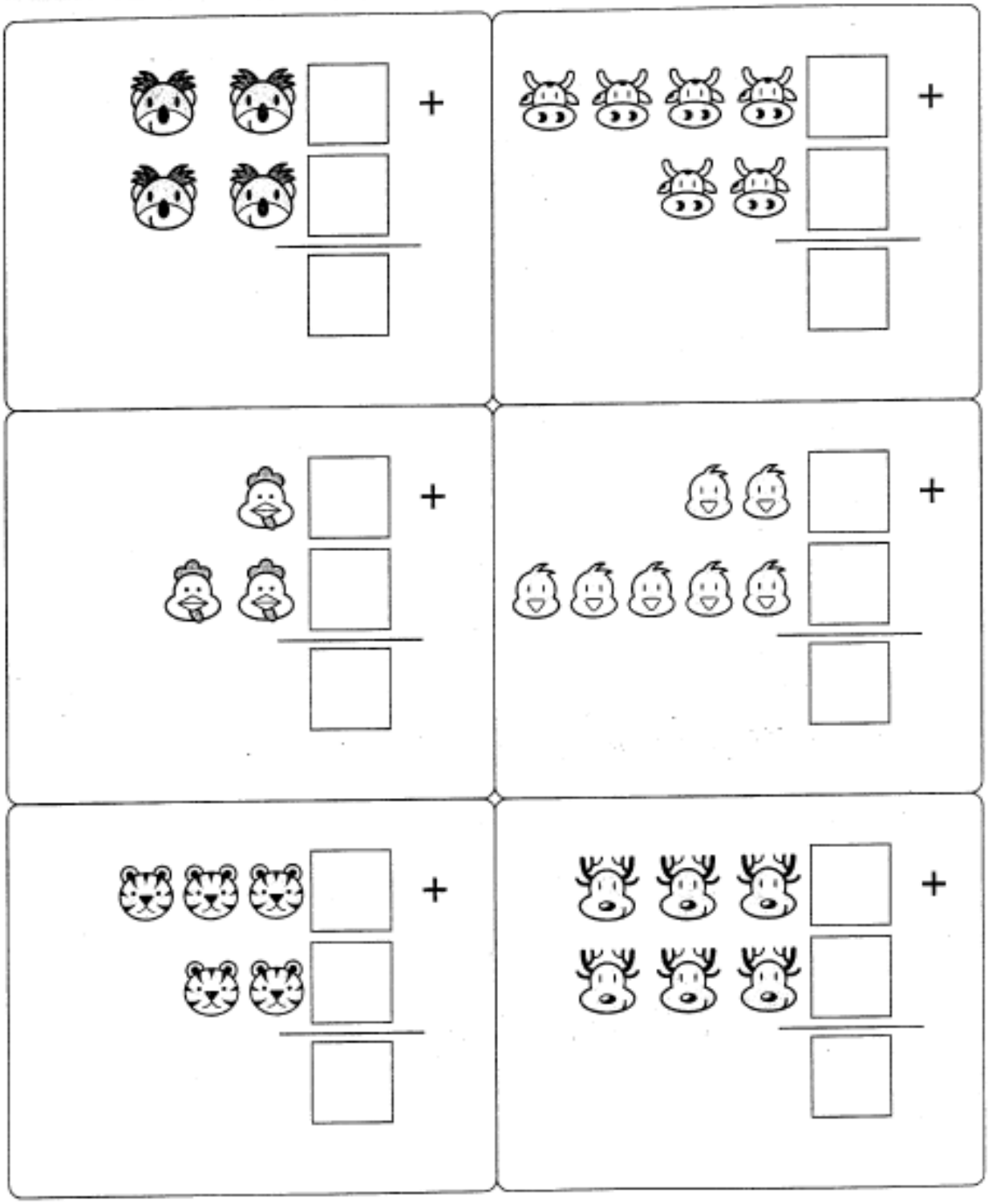