



NOCION DE SUSTRACCION

- Resuelve las sustracciones.




$$\boxed{4} - \boxed{2} = \boxed{}$$

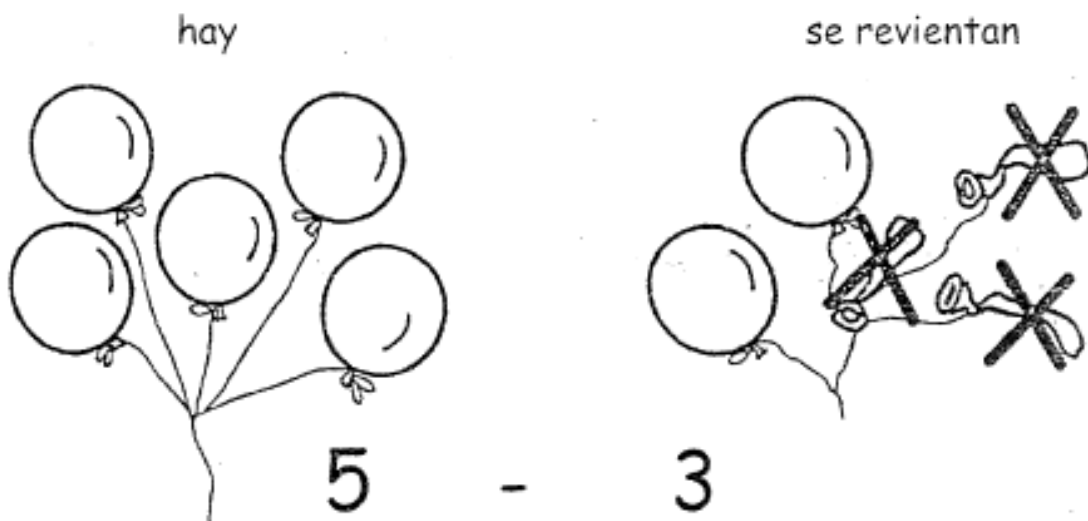


$$\boxed{6} - \boxed{3} = \boxed{}$$

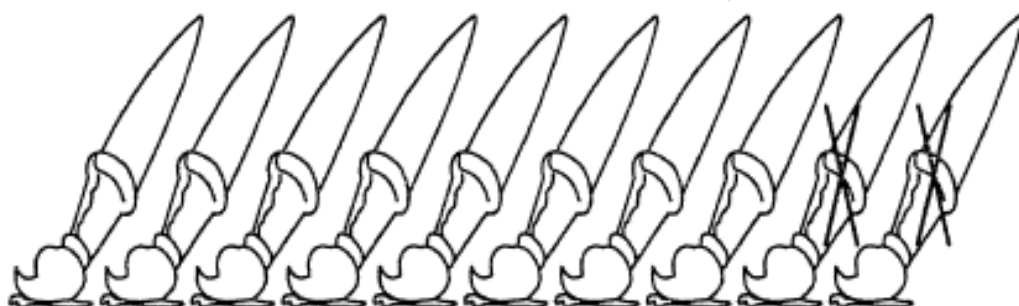

- *Seguimos con Resolviendo las sustracciones.*




$$6 - 2$$



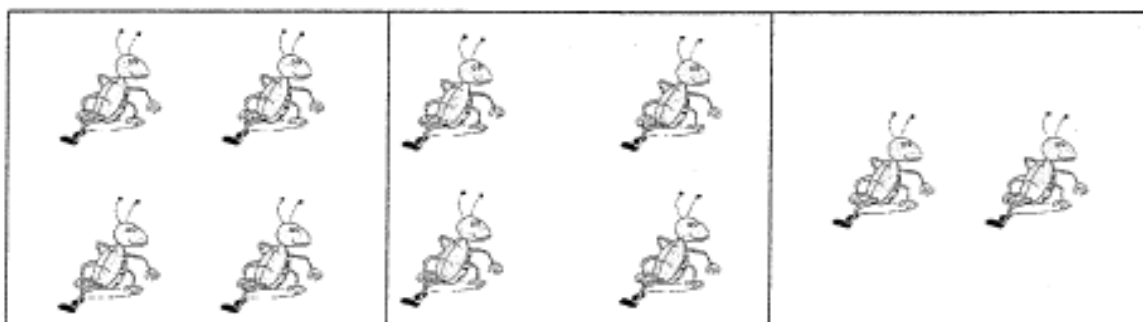
- *Escribe cuantas nos quedad, colorea libremente.*



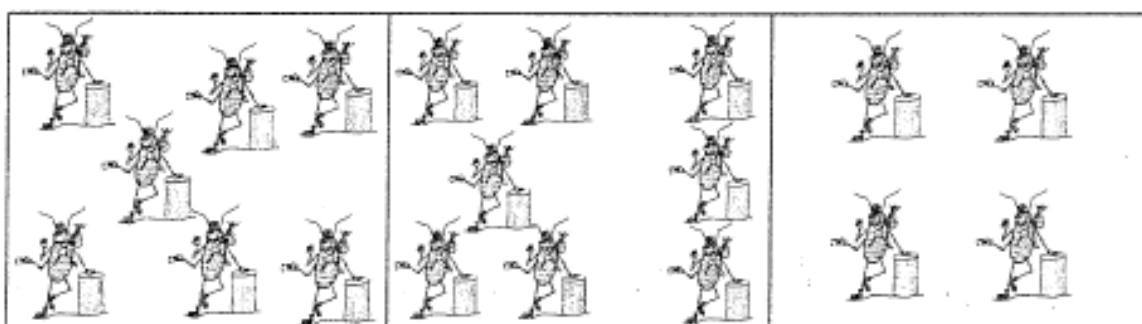
- Resuelve las siguientes restas.



$$5 - 2 = \square$$



$$4 - 2 = \square$$



$$7 - 3 = \square$$

- *Seguimos resolviendo las restas, colocamos los resultados.*



$$3 - 1 = \square$$



$$5 - 2 = \square$$



$$4 - 3 = \square$$

- Resuelve las restas de conjuntos, colorea libremente.

- =



- =