TREINTA Y TRES

- *Delinea el número 33 con plumón delgado.*

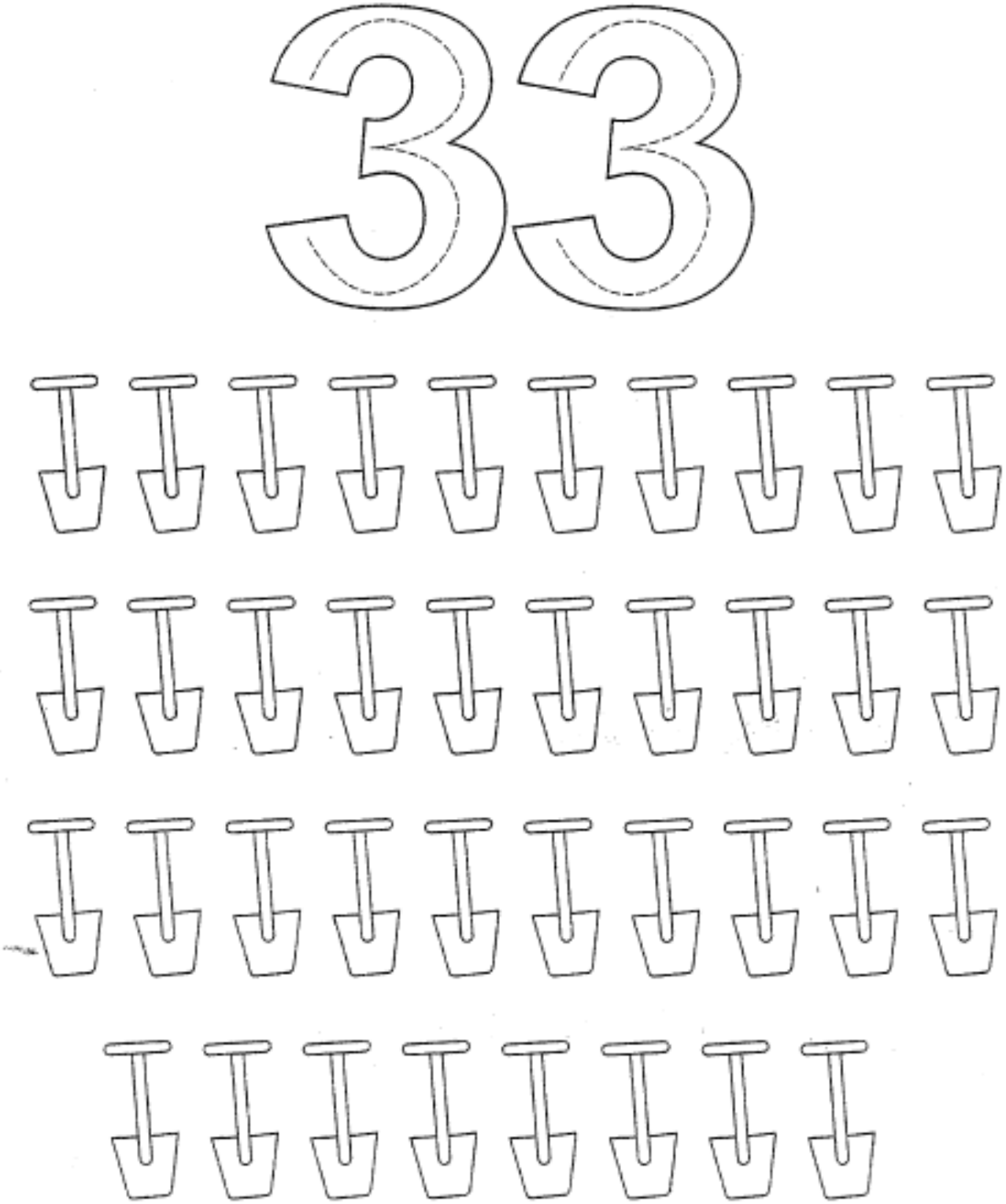

- *Cuenta y encierra 33 elementos*

- *Dibuja 33 círculos en el conjunto.*
- *Transcribe con lápiz.*

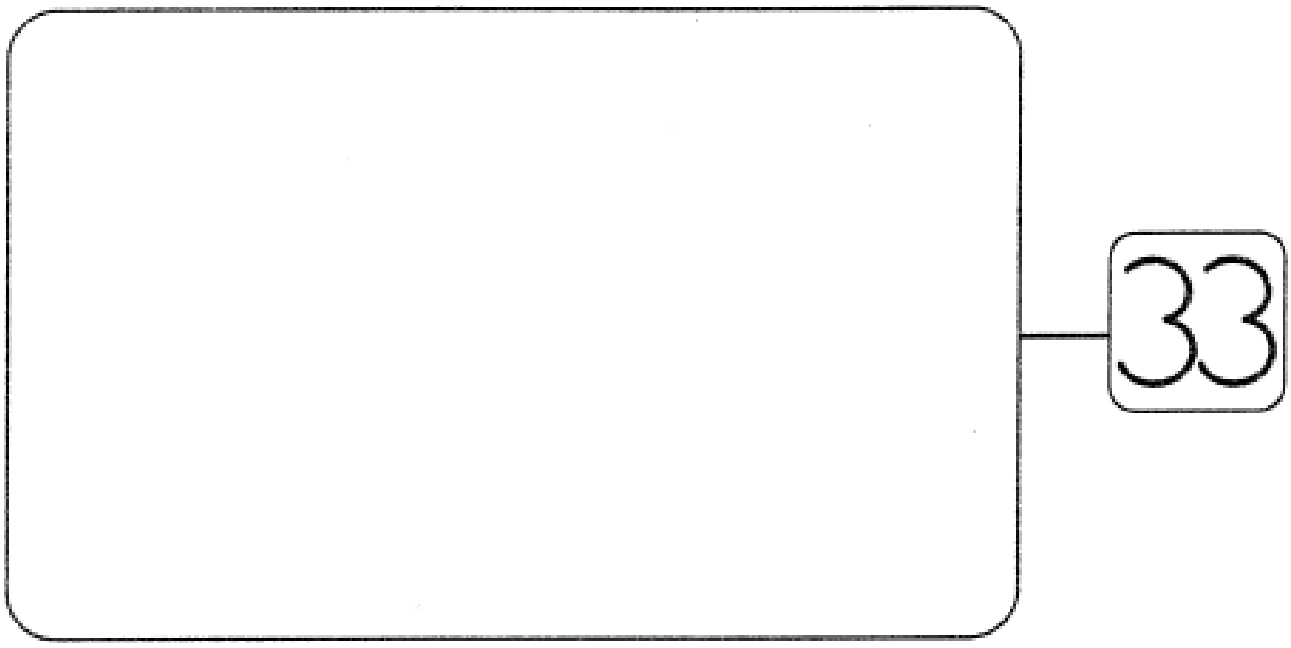

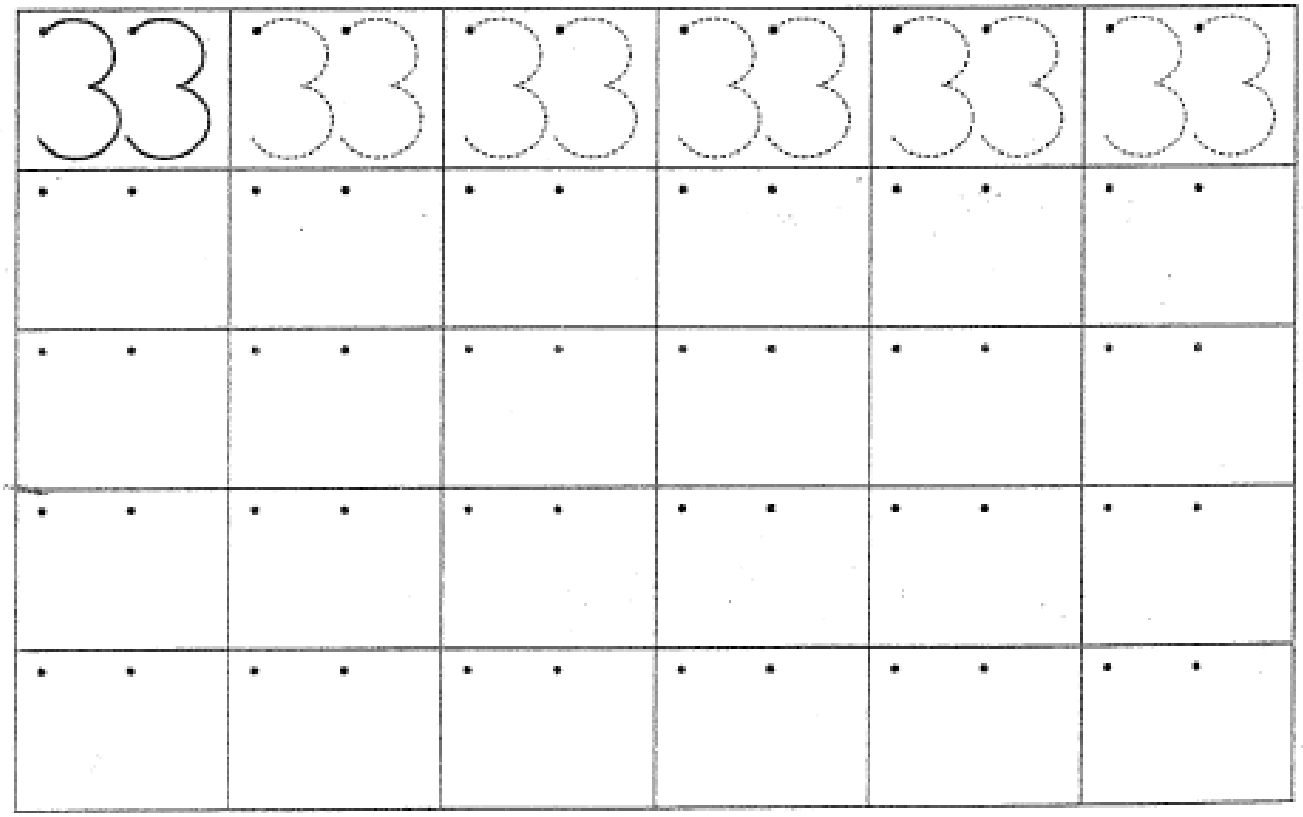

- *Coloca el signo según corresponda.*

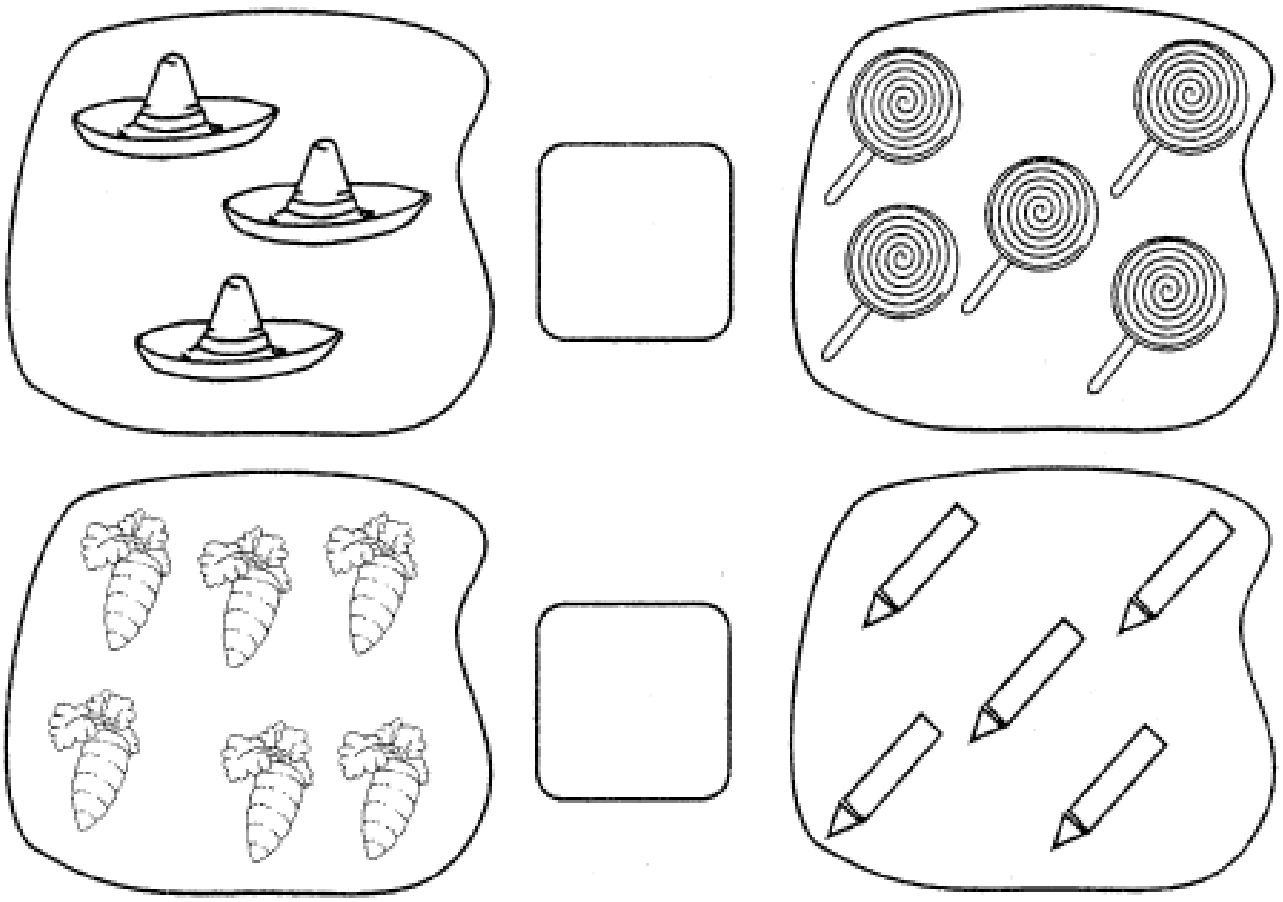

4	☐	6
5	☐	9
8	☐	5
10	☐	10
3	☐	6
7	☐	7