CONTAR FIGURAS

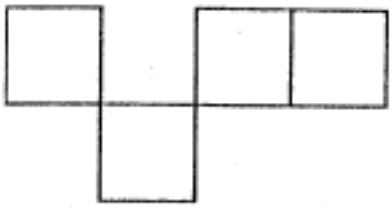

- *Contamos todos los cuadrados, marca el resultado correctamente.*

a) 2 b) 3

c) 4 d) 5

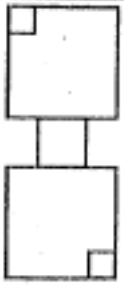

a) 2 b) 5

c) 6 d) 8

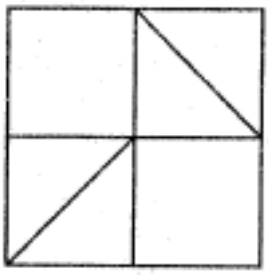

a) 5 b) 6

c) 7 d) 8

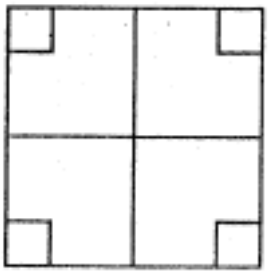

a) 7 b) 8

c) 9 d) 10

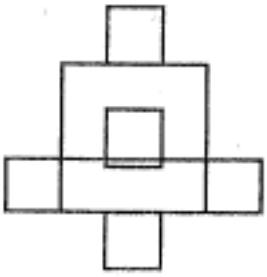

a) 8 b) 7

c) 6 d) 5

- *Resuelve copiando los modelos en el recuadro de alado.*

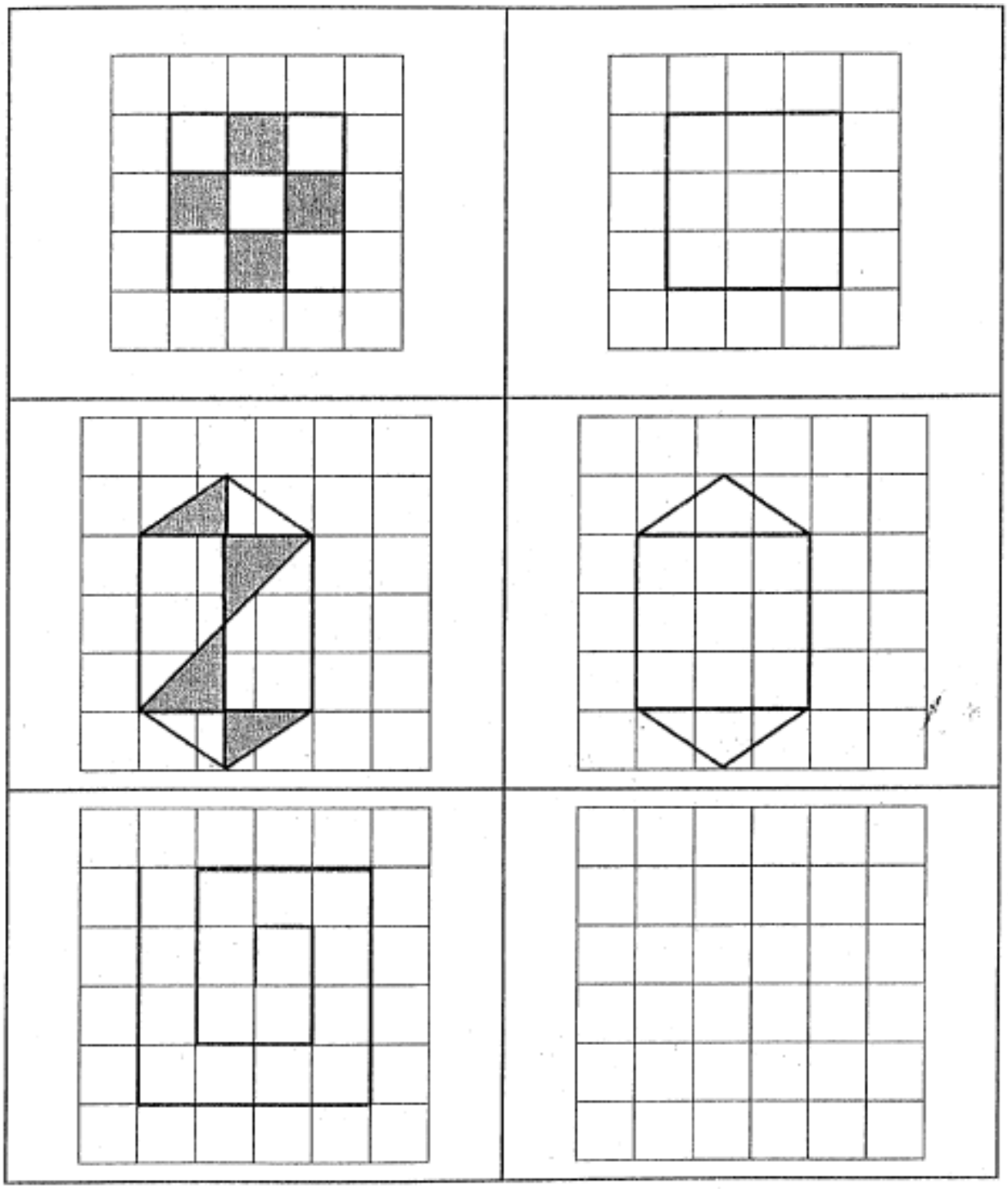

- *Encuentra y marca con una x la figura diferente.*

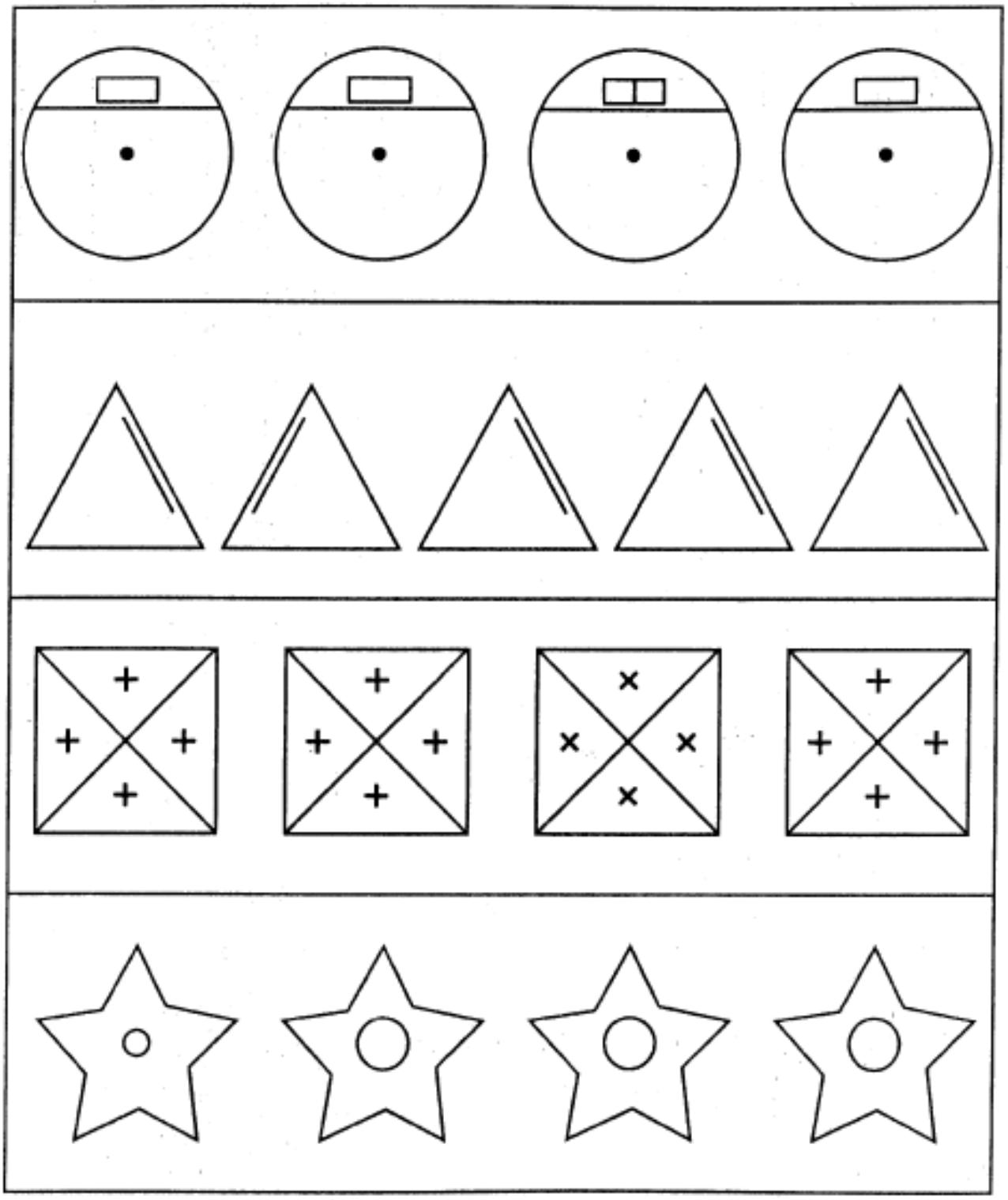