PARTES DE UN TODO

- *Colorea las partes que forman que forman la figura de la izquierda.*
- *Marca la que no forma parte.*

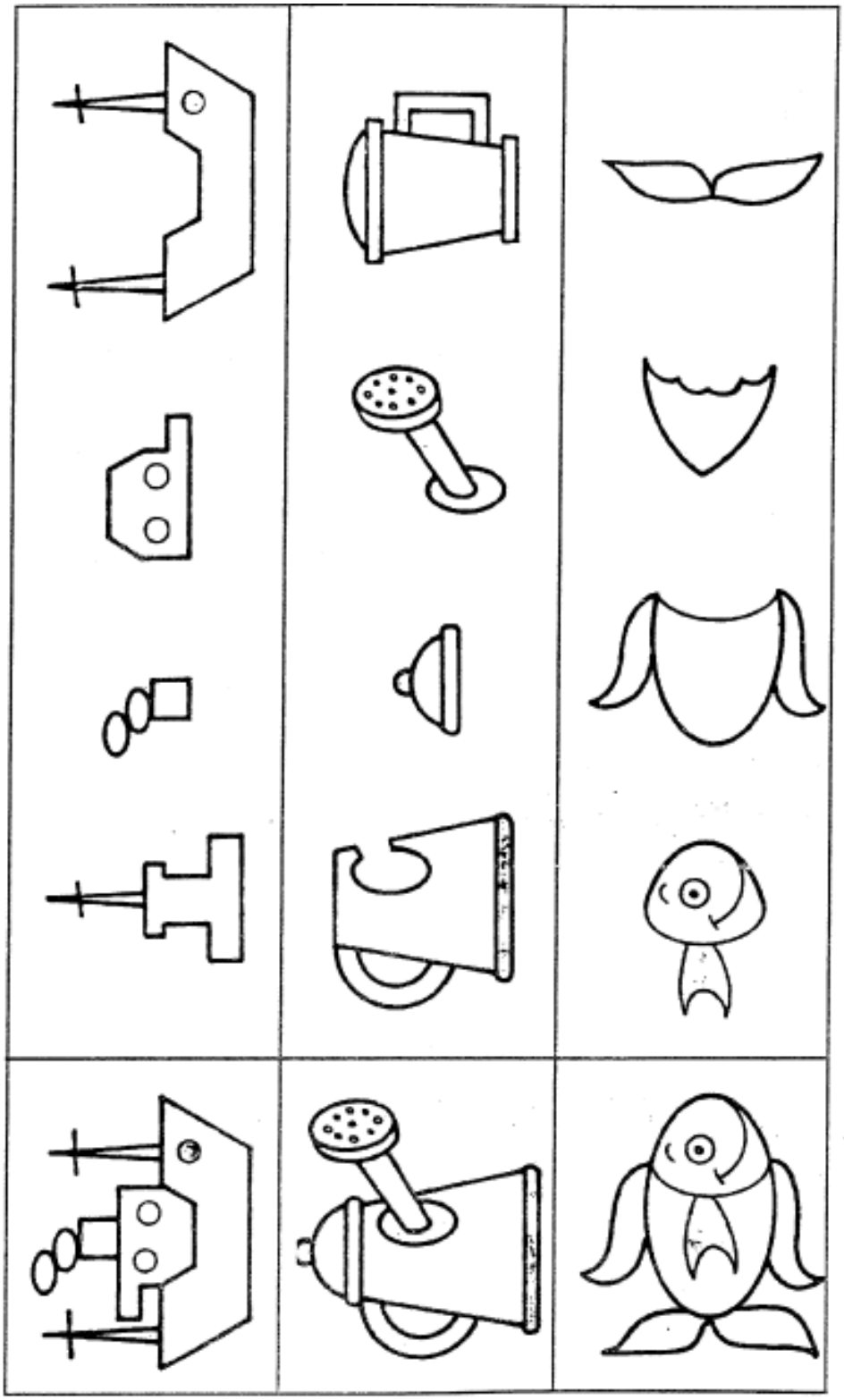

- *Continua con los conteos de figuras.*

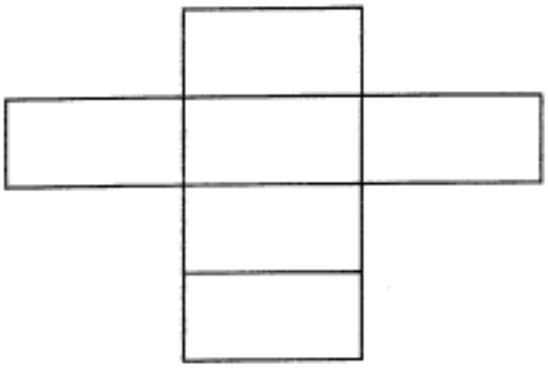

¿Cuántos ▭ hay?

▭ = _____

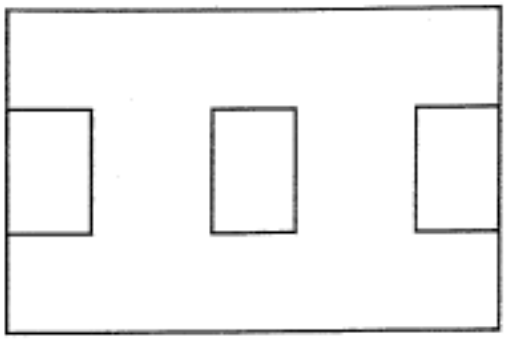

¿Cuántos ▭ hay?

▭ = _____

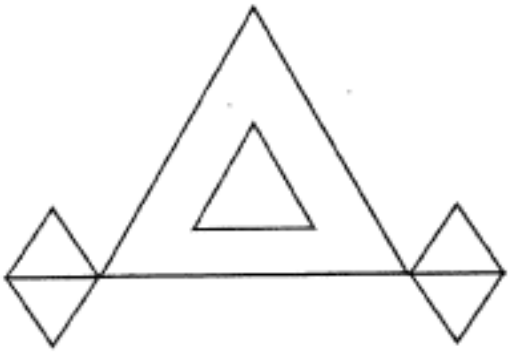

¿Cuántos △ hay?

△ = _____

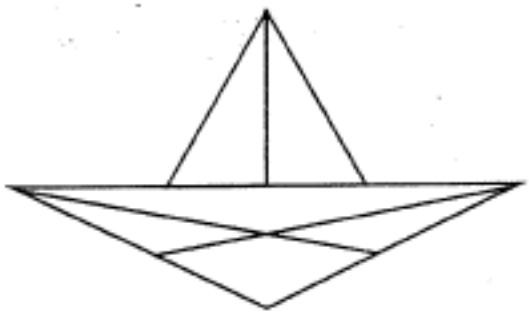

¿Cuántos △ hay?

△ = _____

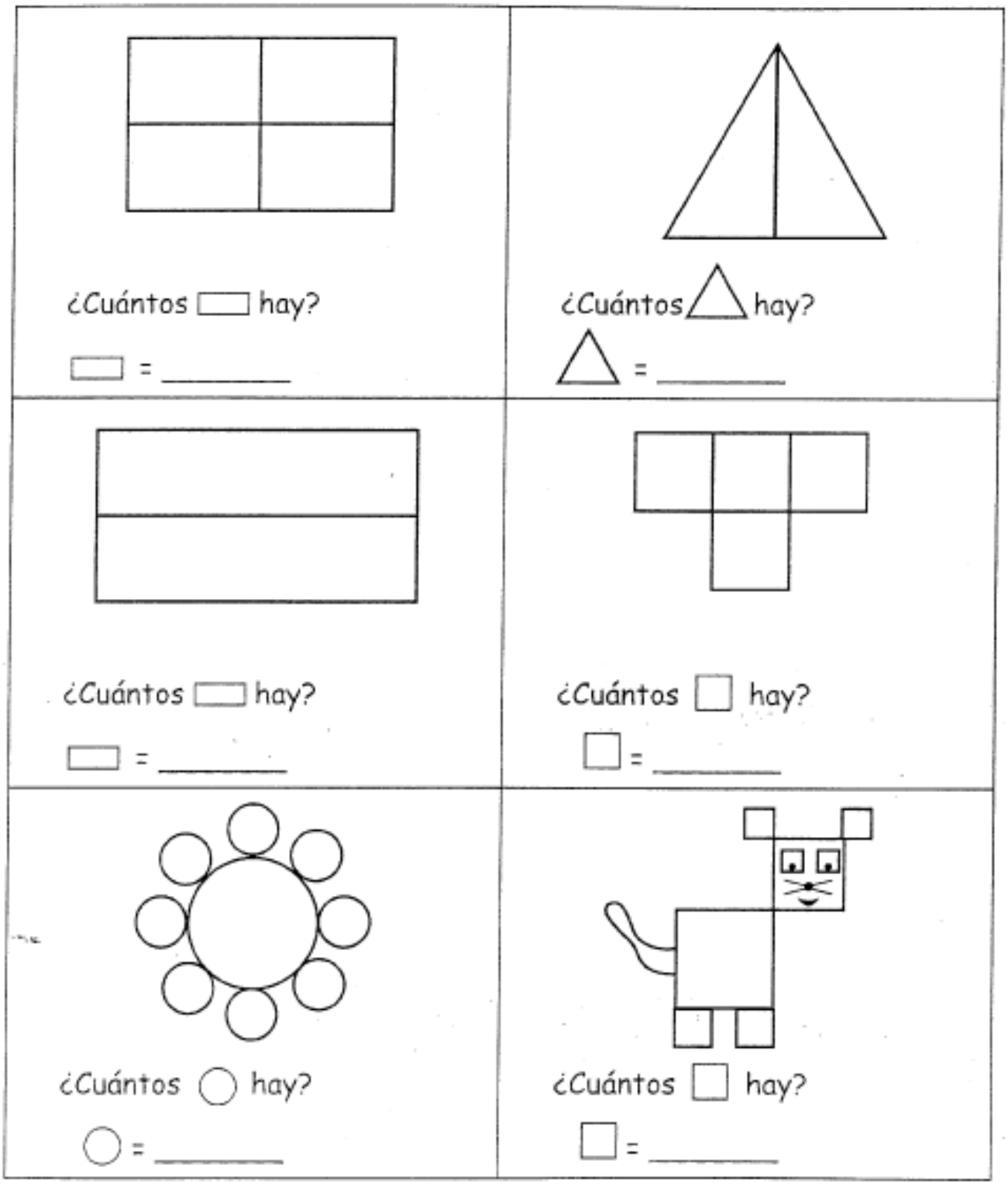

- *Continuamos resolviendo el ejercicio de conteo de figuras.*