VAMOS A CONTAR FIGURAS

- *Marca con una x la respuesta correcta.*

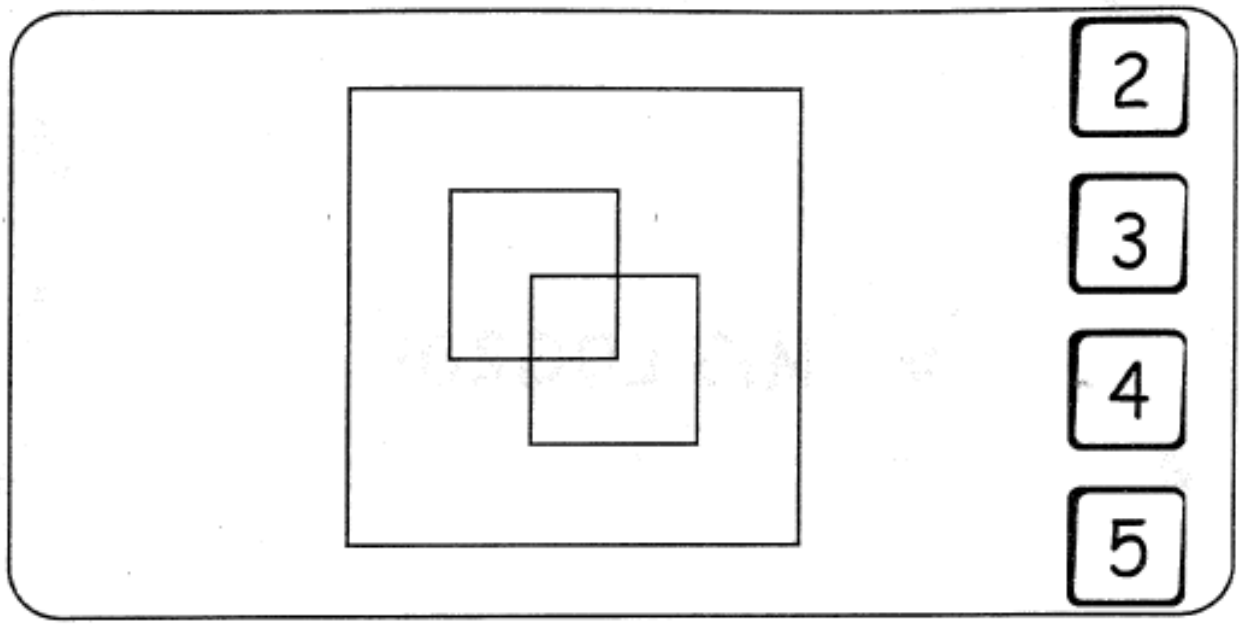

• ¿Cuántos cuadrados identificas en la figura?

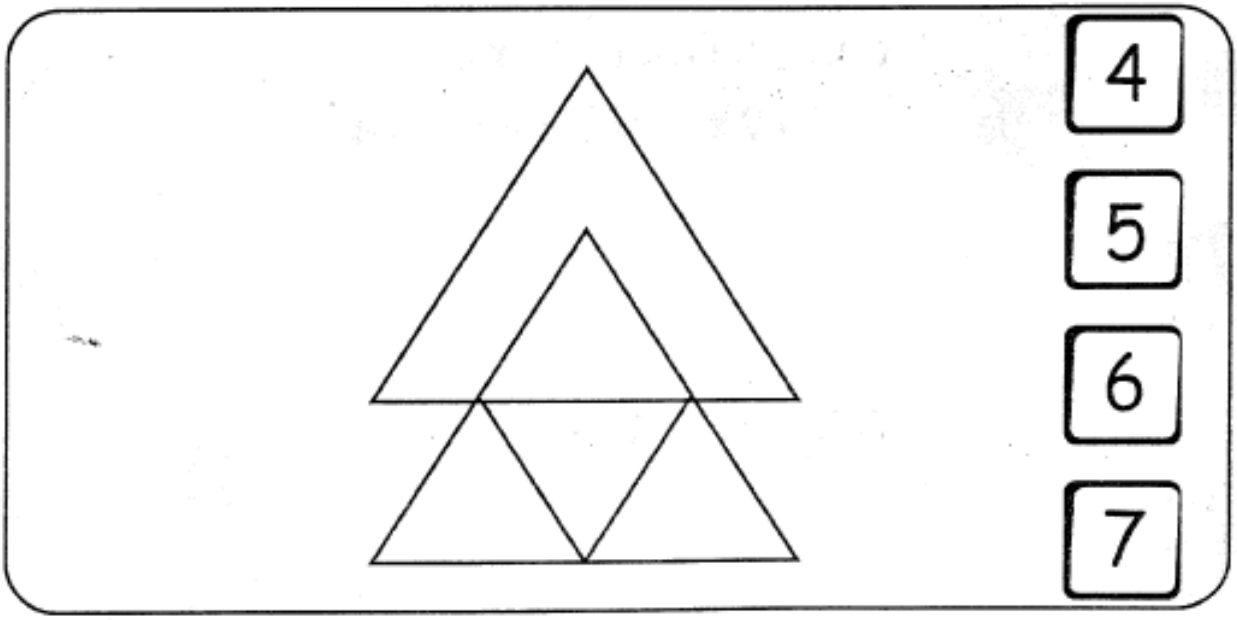

• ¿Cuántos triángulos tiene la figura?

- *Cuenta y marca la respuesta correcta.*

• ¿Cuántos ▭ observas?

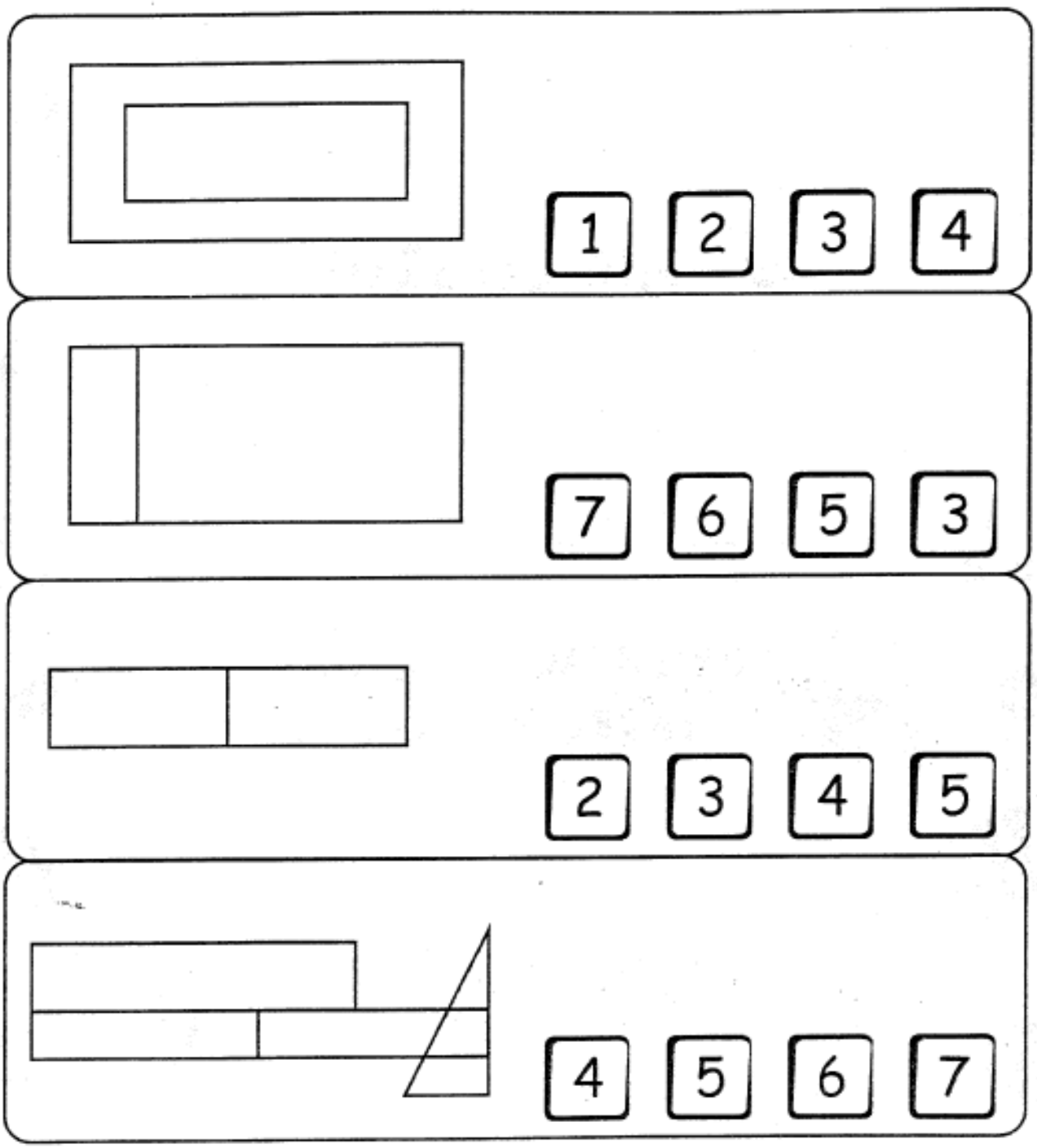

- *Cuenta y marca la respuesta correcta.*

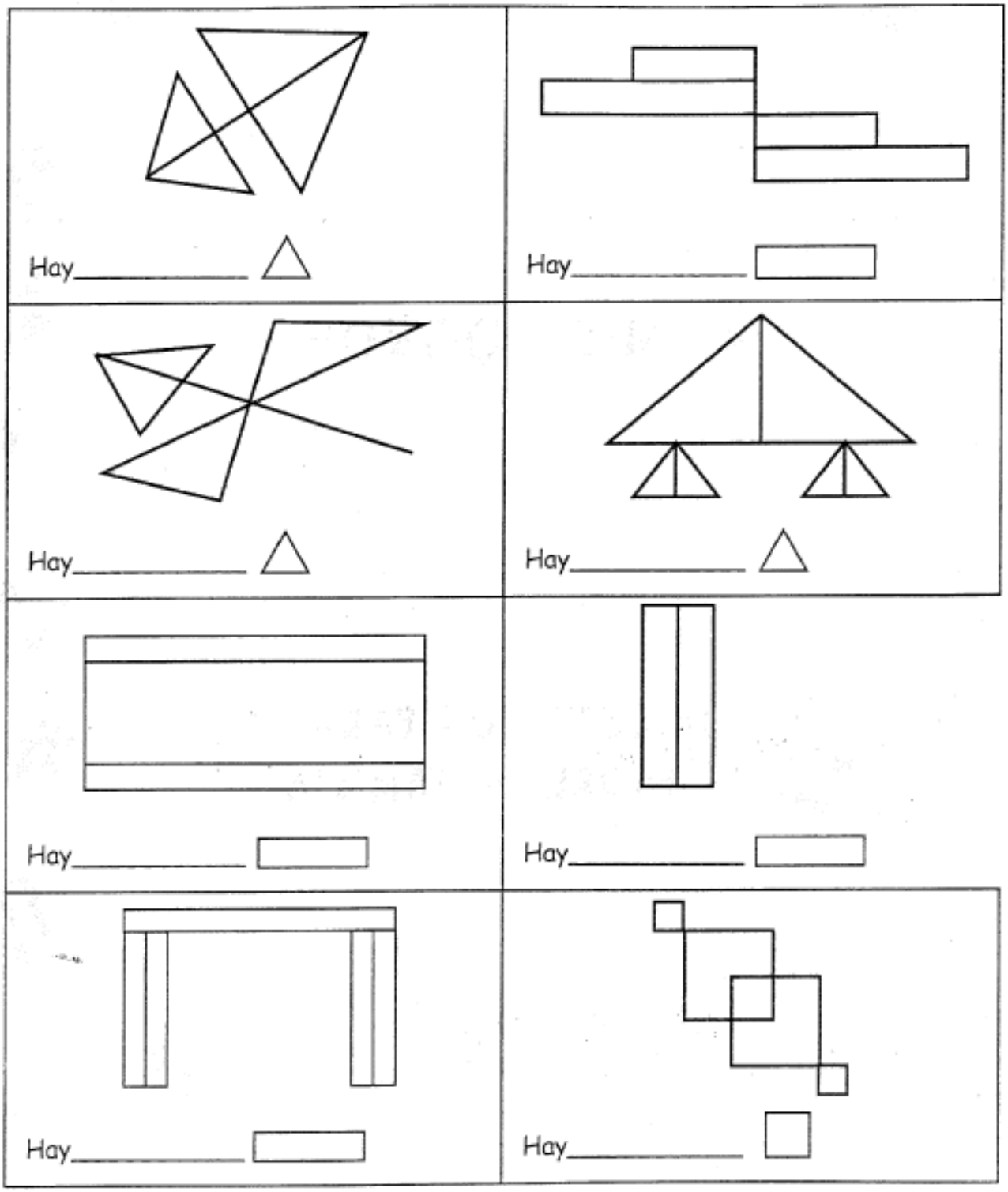